Connect

Name _____

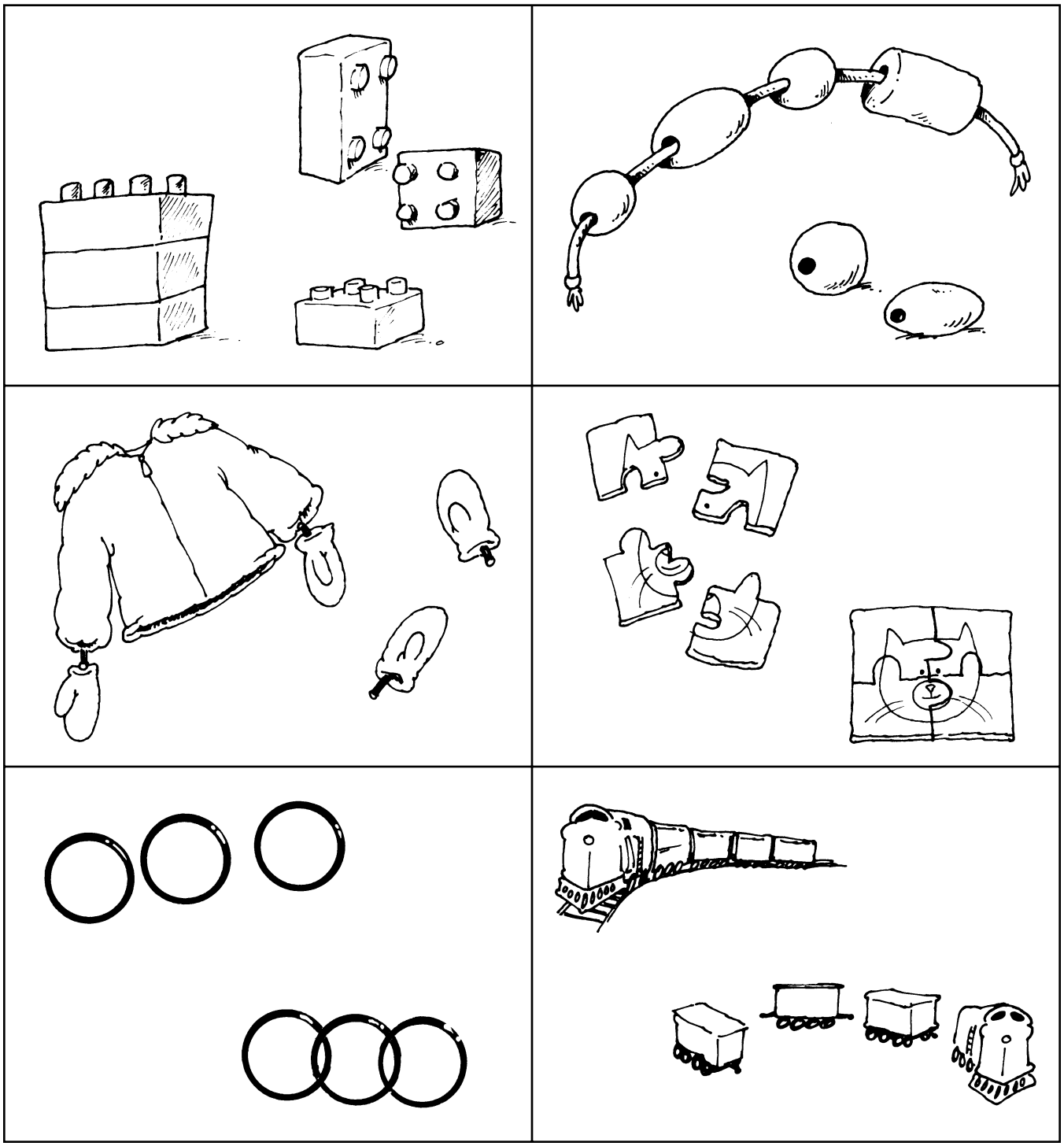

Circle the picture in each box that shows things connected.

Why does an electrician turn off the electricity before he connects electrical wires?

Copyright © 1997 LinguiSystems, Inc.

Both-Each

Name _____

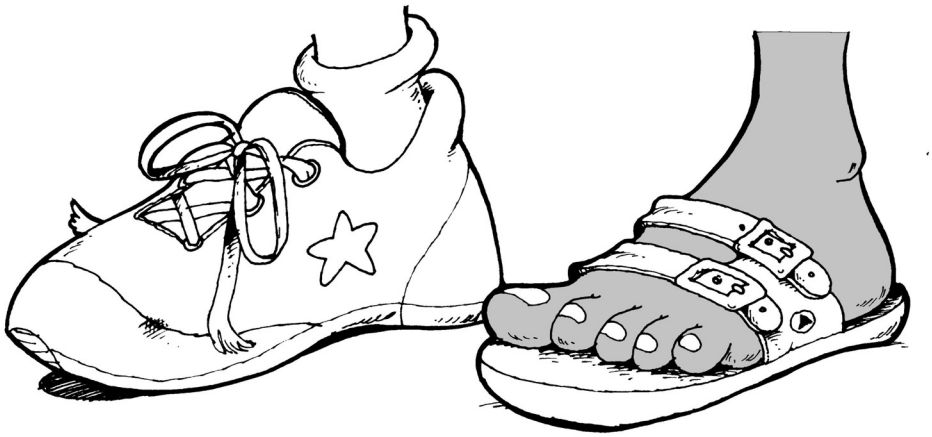

Look at these pictures. Then read each sentence below. Circle **T** if it is true. Circle **F** if it is false.

1. Both shoes have shoe strings. **T** **F**

2. Each shoe has a sole. **T** **F**

3. You wear both shoes to play basketball. **T** **F**

4. You wear both shoes in the snow. **T** **F**

5. Each shoe has a strap. **T** **F**

6. Each shoe has a heel. **T** **F**

Now write two of your own true and false sentences about these shoes. Have a friend circle **T** for true or **F** for false.

1. _____ **T** **F**

_____

2. _____ **T** **F**

_____

Copyright © 1997 LinguiSystems, Inc.

Every

Name _____

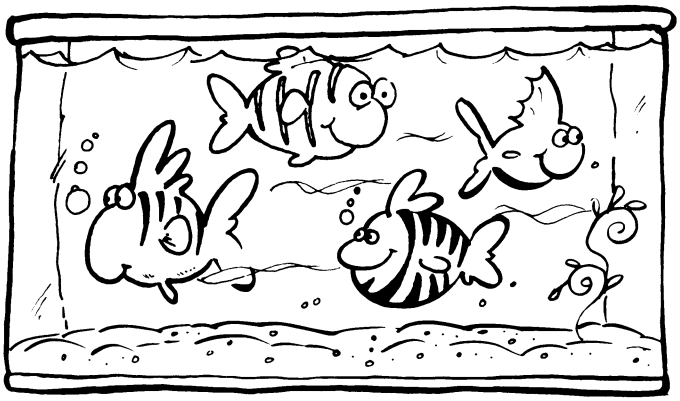

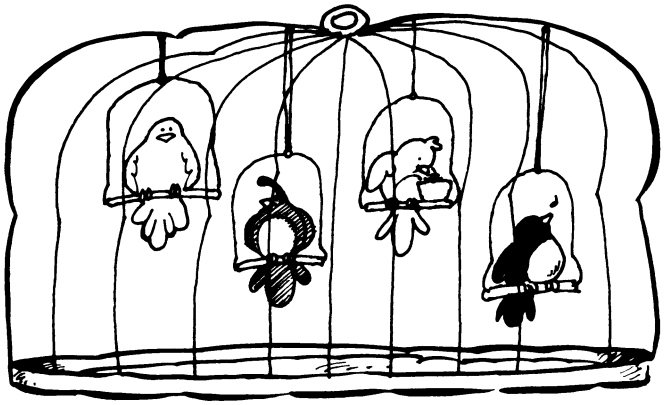

Read the sentences under each picture. Circle **T** if the sentence is true. Circle **F** if it is false.

Every fish has stripes.	**T**	**F**
Every fish has fins.	**T**	**F**
Every fish has a tail.	**T**	**F**

Every bird has a beak.	**T**	**F**
Every bird is eating.	**T**	**F**
Every bird is sitting on a perch.	**T**	**F**

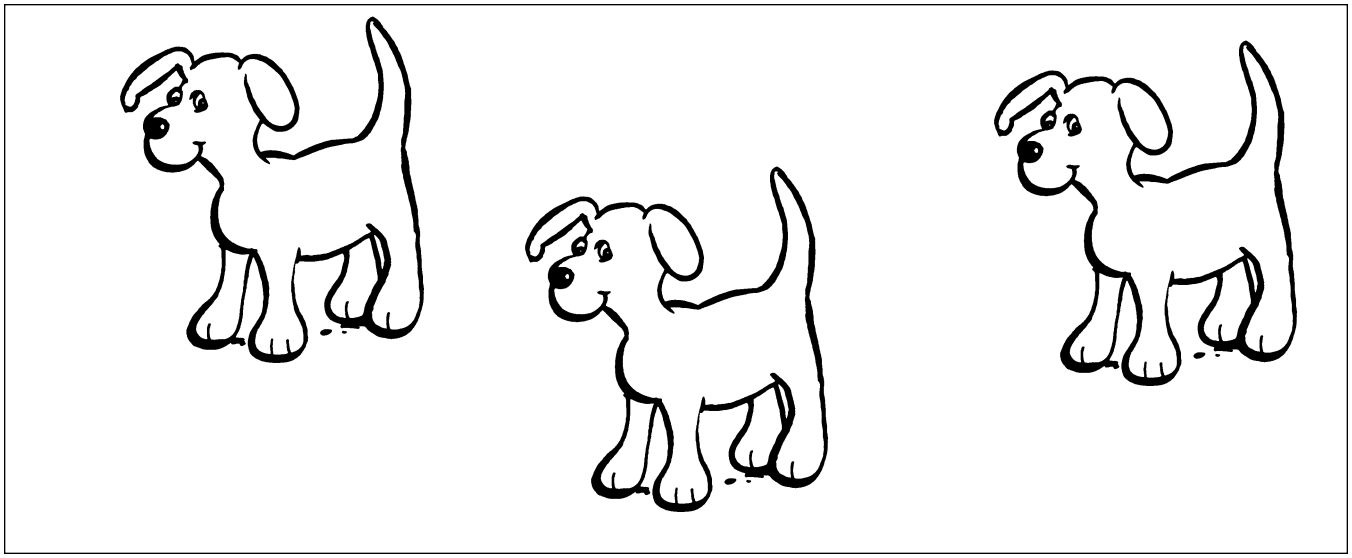

Now follow the directions to finish this picture.

Draw a food dish for every puppy.
Draw spots on every puppy.
Draw a collar on every puppy.

What else does every puppy have?

Copyright © 1997 LinguiSystems, Inc.

Second-Minute-Hour

Name _____

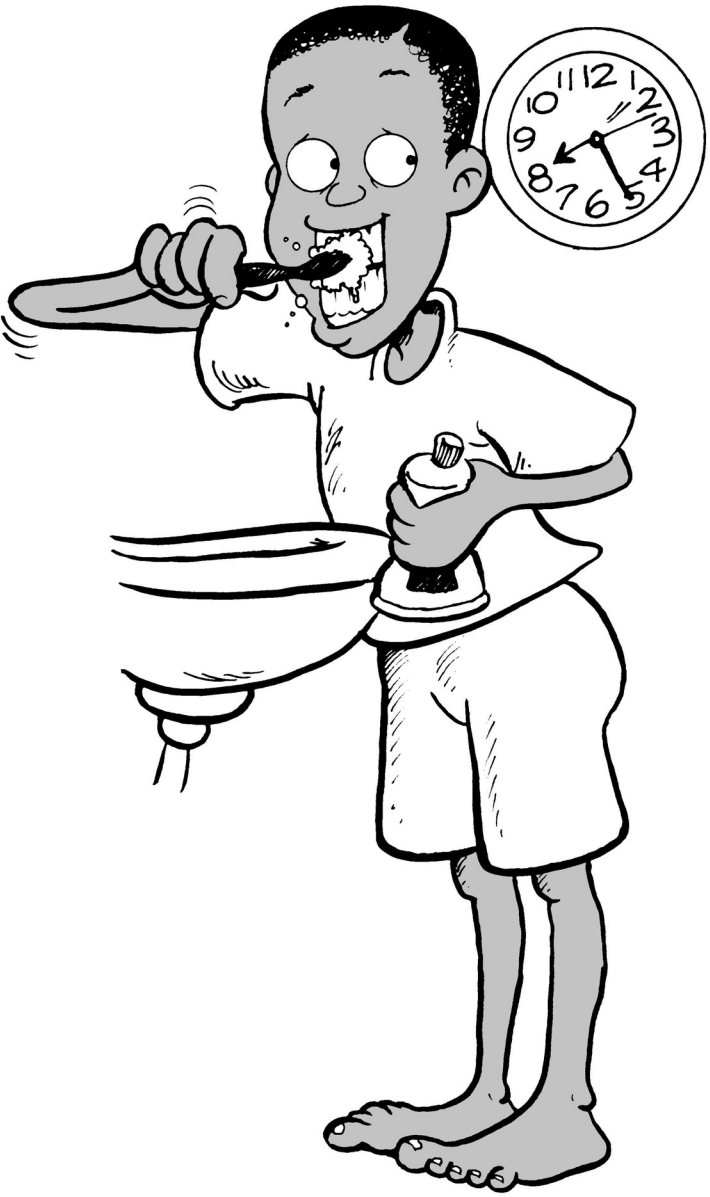

How long would it take to do each of these activities? Fill in the blank with the correct word from the box. You'll use the words more than once.

seconds minutes hours

1. brush your teeth _____
2. rake all the leaves _____
3. wave good-bye _____
4. paint a house _____
5. write a paragraph _____
6. do a math problem _____

What might take a whole day to do?

Copyright © 1997 LinguiSystems, Inc.